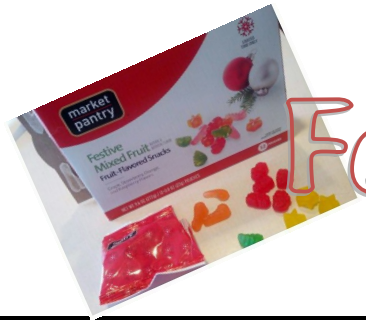

Festive Fruit Snack Sort!

Red Santa	Green Tree
Pink Candy cane	Yellow Star

I have the most…

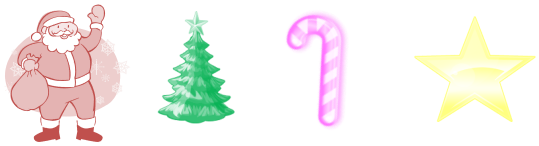

I have the least…

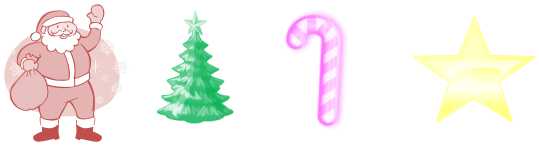

If I count them all, I have _____ fruit snacks altogether.

If I eat one, I have _____.

My favorite taste is…

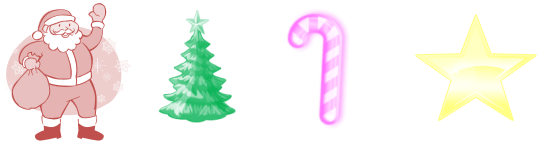

Sheet Copyright C. Gallagher www.teachingheart.net Graphics Microsoft Office. 2012

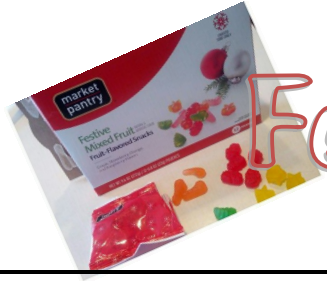

Festive Fruit Snacks FUN!

1. Sort and Tally

Red Santa	Green Tree	Pink Candy Cane	Yellow Star

2. Graph

7				
6				
5				
4				
3				
2				
1				

3. Read It!

1.) Which fruit did you have the most of?

_____

2.) Which fruit did you have the least of?

_____

3.) Do you have more trees on stars?

_____

4.) Do you have more candy cane shapes or stars? _____

5.) How many Santa shapes and tree shapes do you have altogether?_____

6.) If you eat one star shape, how many would you have left? _____

Sheet Copyright C. Gallagher www.teachingheart.net Graphics Microsoft Office. 2012